

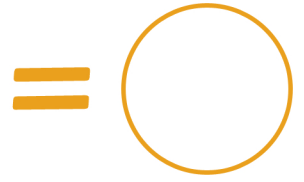


Farm Subtraction



Write down the answers in the circles.





$$3-3$$




$$3-1$$




$$4-2$$



$$3-2$$



$$4-3$$




$$5-3$$



Farm Subtraction


Write down the answers in the circles.




Three orange cats minus three orange cats equals a circle.



Three brown chickens minus one brown chicken equals a circle.




Four white lambs minus two white lambs equals a circle.



Three pink pigs minus two pink pigs equals a circle.




Four grey rabbits minus two grey rabbits equals a circle.




Five brown cows minus three brown cows equals a circle.

Farm Subtraction

Write down the answers in the circles.





-




=

=





-




=

=





-




=

=





-




=

=





-




=

=



-



=

=

